Area,CIrcumference of Semicircle

Shape	Area	Circumference
1) 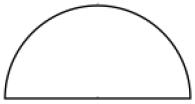 d = 12		
2) 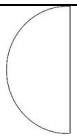 r = 6		
3) 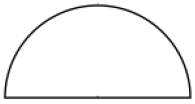 r = 7		
4) 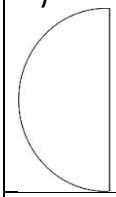 d= 18		
5) 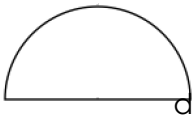 d = 16		
6) 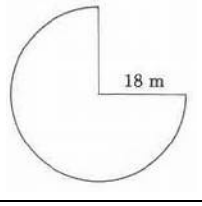		
7) 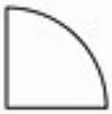 r = 12		