Name : _____ Score : _____

Teacher : _____ Date : _____

Sketch Each Line and Write the Equation

1)

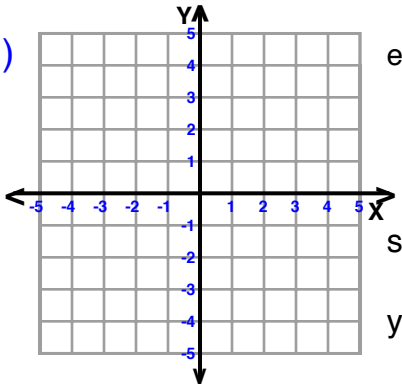

equation _____

slope (m) = $-\frac{7}{6}$

y-intercept = 2

2)

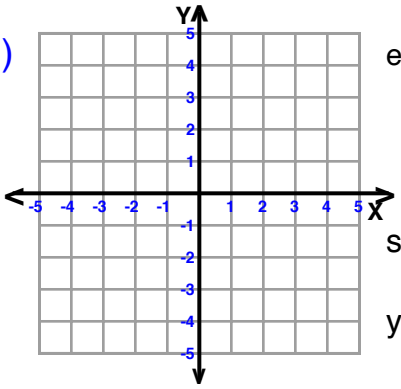

equation _____

slope (m) = $-\frac{3}{4}$

y-intercept = 4

3)

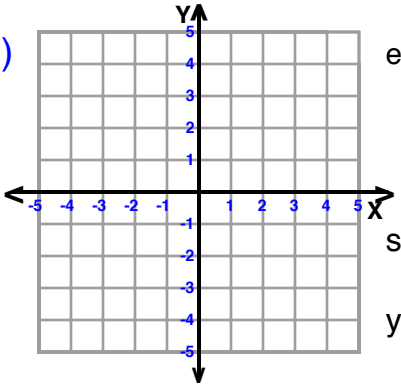

equation _____

slope (m) = $\frac{3}{2}$

y-intercept = 3

4)

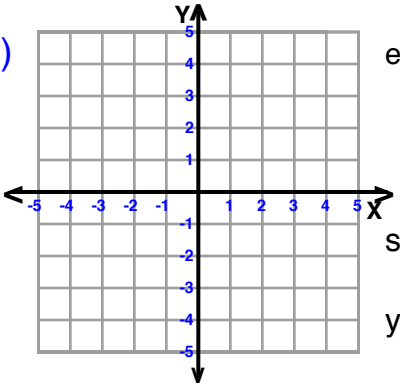

equation _____

slope (m) = - 1

y-intercept = 4

5)

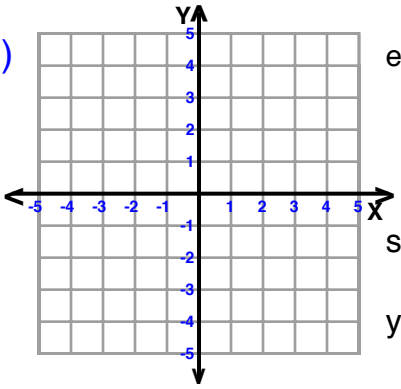

equation _____

slope (m) = - 5

y-intercept = - 3

6)

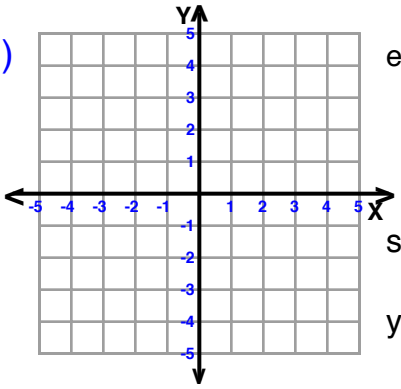

equation _____

slope (m) = $\frac{3}{2}$

y-intercept = 3

7)

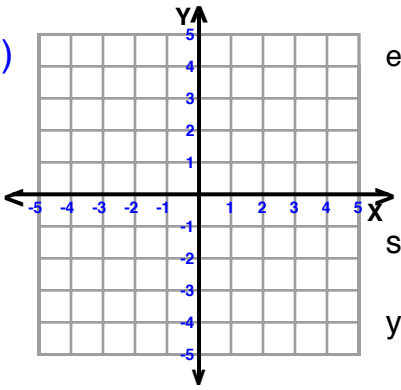

equation _____

slope (m) = - 1

y-intercept = 3

8)

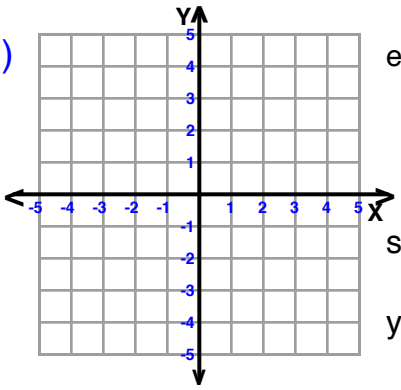

equation _____

slope (m) = - 4

y-intercept = 4

Math-Aids.Com